# Projectile Motion Concept Sheet

Projectile motion is a combination of two separate motions: constant speed horizontally and constant acceleration due to gravity vertically. On this sheet, you will calculate what happens to the components of a projectile's velocity and position, and then graph the positions, much as you did on some previous concept sheets.

For this problem, we have a projectile launched upward with an initial horizontal velocity of 20 m/s and an initial vertical velocity of 30 m/s. Answer the following questions first:

1. What is the actual initial speed of the projectile?

2. What happens to the horizontal component of the velocity as the projectile flies through the air?

3. What happens to the vertical component of the projectile as it flies through the air?

4. At the projectile's maximum height, what is the <u>horizontal</u> component of its velocity?

5. At the projectile's maximum height, what is the <u>vertical</u> component of its velocity?

Now to fill out the chart on the other side by completing the following:

6. Fill out the column for the horizontal velocity ($V_x$) at each point in time. Explain how you filled the chart out, or show your calculations here.

7. Fill out the column for the vertical velocity ($V_y$) at each point in time. Explain how you filled the chart out, or show your calculations here.

# Projectile Motion Concept Sheet

8. Fill out the column for the horizontal position (X) at each point in time. Explain how you filled the chart out, or show your calculations here.

9. Fill out the column for the vertical position (Y) at each point in time. Explain how you filled the chart out, or show your calculations here.

| | *Velocity* | | *Position* | |
|---|---|---|---|---|
| *Time (s)* | *$V_x$ (m/s)* | *$V_y$ (m/s)* | *X (m)* | *Y (m)* |
| 0 | 20 | 30 | 0 | 0 |
| 1 | | | | |
| 2 | | | | |
| 3 | | | | |
| 4 | | | | |
| 5 | | | | |
| 6 | | | | |

10.

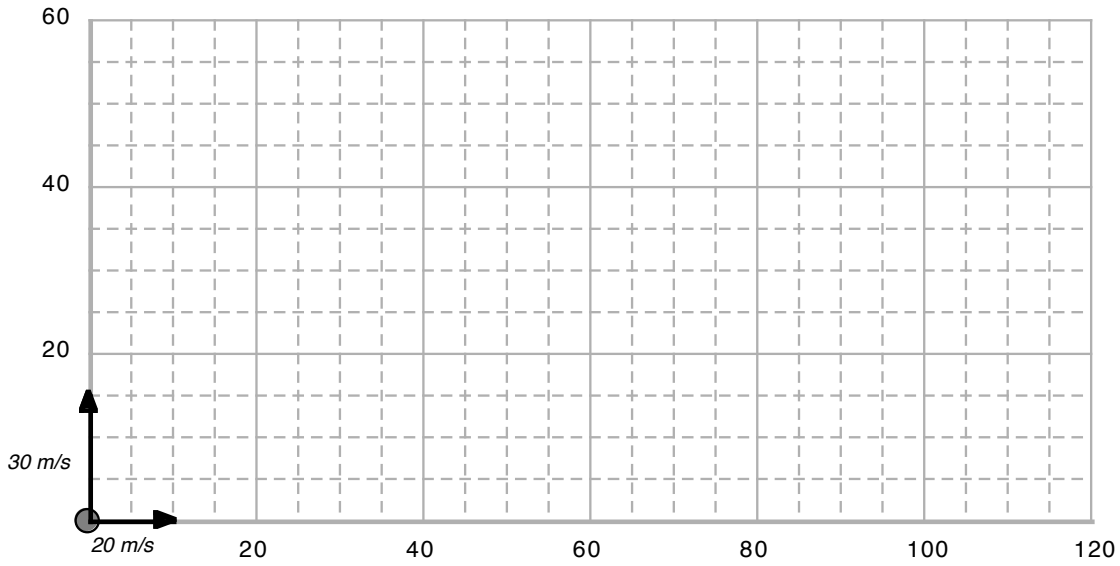

Mark each of the positions of the projectile (X,Y) on the coordinate shown below. Label each position "t=" with the appropriate time. The first position is already done for you.

11. At each position, draw vectors to represent both components of the velocity. Use the scale of 1 square = 10 m/s. The first position is already done for you.

# Projectile Motion Concept Sheet

# Projectile Motion Concept Sheet

**Questions:**

1. Imagine that you did the same thing for a projectile with an initial $V_x$ of 10 m/s and $V_y$ of 30 m/s.
   a. What would be different?

   b. What would be the same?

   c. How long would the projectile be in the air?

   d. What would be the maximum height of this projectile?

   e. How far away would the projectile land?

2. Imagine that you did the same thing for a projectile with an initial $V_x$ of 30 m/s and $V_y$ of 30 m/s.
   a. What would be different?

   b. What would be the same?

   c. How long would the projectile be in the air?

   d. What would be the maximum height of this projectile?

   e. How far away would the projectile land?

# Projectile Motion Concept Sheet

3. If you wanted the projectile to go higher,
   a. what should you change? Explain.

   b. would this affect the time in the air? Explain.

   c. would this affect how far away the projectile landed? Explain.

4.

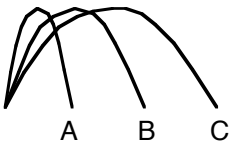

Imagine that three different projectiles were launched across a level field. All the projectiles had the exact same maximum height, but they landed in different places. The paths of the projectiles are shown in the diagram to the right.

   a. Which projectile was in the air the longest time?

   b. Which projectile had the largest initial vertical velocity?

   c. Which projectile had the largest horizontal velocity?

# Projectile Motion Concept Sheet

5.

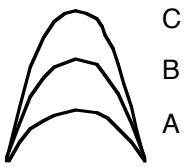

Imagine that three different projectiles were launched across a level field. All the projectiles landed in the same place, but had different maximum heights. The paths of the projectiles are shown in the diagram to the right.

   a. Which projectile was in the air the longest time?

   b. Which projectile had the largest initial vertical velocity?

   c. Which projectile had the largest horizontal velocity?

6.

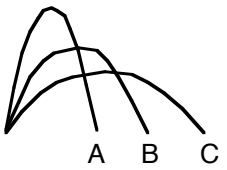

Imagine that three different projectiles were launched across a level field. The projectiles all had different maximum heights and landed in different places. The paths of the projectiles are shown in the diagram to the right.

   a. Which projectile was in the air the longest time?

   b. Which projectile had the largest initial vertical velocity?

   c. Which projectile had the largest horizontal velocity?

7.

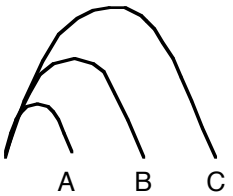

Imagine that three different projectiles were launched across a level field. The projectiles all had different maximum heights and landed in different places. The paths of the projectiles are shown in the diagram to the right.

   a. Which projectile was in the air the longest time?

   b. Which projectile had the largest initial vertical velocity?

   c. Which projectile had the largest horizontal velocity? *(Be careful!)*